Name: _____ Class ID: _____

Mini Quiz on Notes

Note/ Rest	Name	Number of Beats in 4-4 Time
𝅝		
𝄻		
𝅗𝅥		
𝄼		
♩	quarter note	1
𝄽		
♪		
𝅘𝅥𝅯		
♫	Same as ♪ ♪	
𝅘𝅥𝅰𝅘𝅥𝅰𝅘𝅥𝅰𝅘𝅥𝅰	Same as 𝅘𝅥𝅯 𝅘𝅥𝅯 𝅘𝅥𝅯 𝅘𝅥𝅯	